مسابقة في مادة الفيزياء
المدة: ثلاث ساعات

الاسم:
الرقم:

This exam is formed of 4 exercises in 4 pages numbered from 1 to 4.
<u>The use of non-programmable calculators is allowed.</u>

<u>First exercise</u> (7pts) <u>Moment of inertia of a disk</u>

Consider a homogeneous disk (D) of mass m = 400 g and of radius R =10 cm.
The object of this exercise is to determine, by two methods, the moment of inertia I_o of (D) about an axis (Δ_0) perpendicular to its plane through its center of mass G.
Neglect all friction. Take: $0.32\pi = 1$; $g = 10\ m/s^2$; $\sin\theta = \theta_{(rd)}$ for small θ .

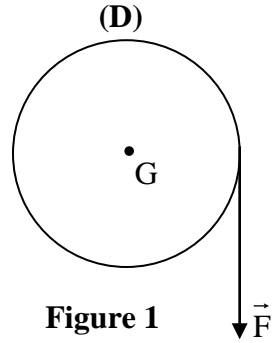

Figure 1

A- First method

The disk (D) is free to rotate about the horizontal axis (Δ_0) that is perpendicular to its plane through its center G (fig.1). This disk starts from rest, at the instant $t_0 = 0$, under the action of a force $\vec{F}$ of constant moment about (Δ_0) and of magnitude $\mathcal{M} = 0.2$m.N. At the instant $t_1 = 5$s, (D) rotates then at the rotational speed $N_1 = 80$ turns/s.

1) ***a***- Give the names of the external forces acting on (D) and represent them on a diagram.
b- Show that the resultant moment of these forces, about (Δ_0), is equal to the moment $\mathcal{M}$ of the force $\vec{F}$.
c- Specify, using the theorem of angular momentum, the nature of the motion of (D).

2) ***a***- Find the expression of the angular momentum σ of the disk, about (Δ_0) , as a function of t.
b - Determine the value of I_o.

B – Second method

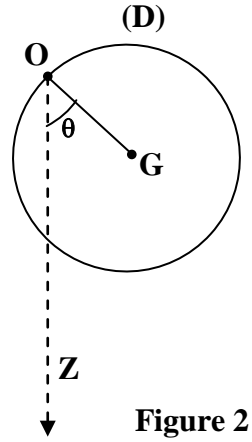

Figure 2

The disk (D) is free to oscillate about a horizontal axis (Δ), perpendicular to its plane through a point O of its periphery
We denote by I the moment of inertia of (D) about (Δ).We shift (D), from its equilibrium position , by a small angle θ_0 and then we release it without initial velocity , at the instant $t_0 = 0$.
The position of (D) is defined, at any instant t , by the angle θ that the vertical axis OZ makes with OG .
$\theta' = \dfrac{d\theta}{dt}$ represents the angular velocity of (D) at the instant t (fig. 2).
The horizontal plane passing through the point O is taken as a gravitational potential energy reference.

1) Determine, at the instant t, the mechanical energy of the system [(D),Earth], in terms of I , m , g, R, θ , and θ'.
2) Derive the second order differential equation that describes the oscillatory motion of (D).
3) Deduce the expression of the period T of the oscillations of (D) in terms of I , m , g , and R .
4) The time taken by the compound pendulum thus formed to perform 10 oscillations is 7.7s. Determine the value of I .
5) Knowing that I_o and I are related by the relation $I = I_o + mR^2$, find again the value of I_o.

Second exercise (7 pts) Identification of an electric component

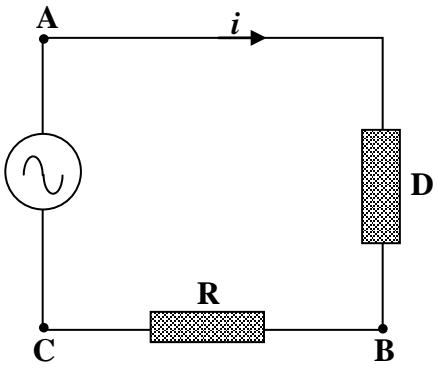

Figure 1

We intend to exploit a waveform and identify an electric component (D) of physical characteristic X. (D) may be:
- a resistor of resistance $X = R_1$
- or a capacitor of capacitance $X = C$
- or a coil of inductance $X = L$ and of negligible resistance.

In order to do that, we connect (D) in series with a resistor of resistance $R = 40\,\Omega$ across a generator delivering across its terminals an alternating sinusoidal voltage:

$$u_g = u_{AC} = 4\sqrt{2}\cos(100\,\pi t),\ \text{(u in V and t in s)}\quad \text{(fig.1).}$$

The circuit thus carries an alternating sinusoidal current *i*.

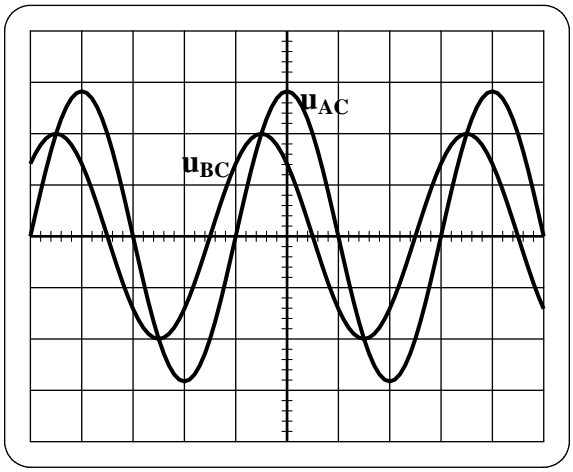

An oscilloscope, conveniently connected, displays the waveforms that represent the variation, as a function of time, of the voltage $u_{AC} = u_g$ on channel 1 and that of the voltage $u_{BC} = u_R$ across the resistor on channel 2 (fig.2). The vertical sensitivity on channel 2 is 2V/div.

1) Redraw the figure 1 showing the connections of the oscilloscope.

2) ***a***- Calculate the value of the period T of the voltage u_g.

b- Determine the horizontal sensitivity of the oscilloscope.

3) ***a***- The waveform of u_{BC} represents the "image" of the current *i*. Why?

b- Specify the nature of the component (D). Justify your answer.

4) ***a***- Determine the phase difference between u_{AC} and u_{BC}.

b- Determine the maximum value I_m of the current *i*.

c- Write the expression of *i* as a function of time .

5) ***a***- Show that u_{AB} may be written in the form:

$$u_{AB} = \frac{0.1}{100\pi X}\sin\left(100\pi\, t + \frac{\pi}{4}\right)$$

6) Applying the law of addition of voltages, determine X by giving t a particular value.

Third exercise (6 ½ pts) Interference of light

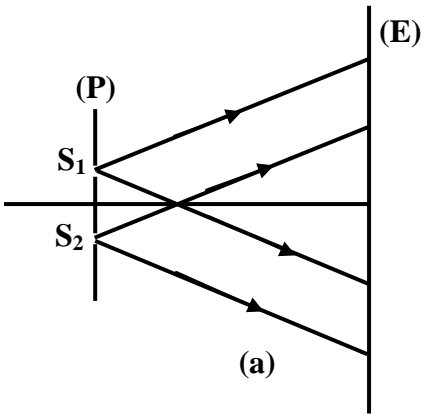

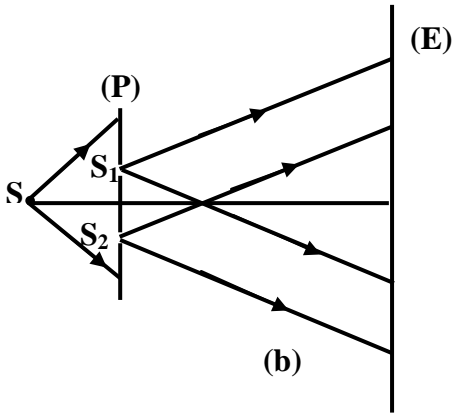

A- Conditions to obtain a phenomenon of interference

We are going to use Young's double slit and two identical lamps.
Consider each of the two set-ups (a) and (b) drawn below.

In the set-up (a), each of the slits S_1 and S_2 is illuminated by a lamp; the two lamps emit the same radiation. In the set-up (b), S_1 and S_2 are illuminated by a lamp placed at S next to a very narrow slit parallel to S_1 and S_2 ; the lamp emits the same preceding radiation.

1- The radiations emitted by the sources S_1 and S_2 in the two set-ups (a) and (b) have a common property. What is it?

2- One property differentiates the radiations issued from S_1 and S_2 in the set-up (a) from those issued from S_1 and S_2 in the set-up (b). Specify this property.

3- The set-up (b) allows us to observe the phenomenon of interference. Why ?

B- Interference and measurement

We intend to perform a series of experiments about interference using Young's slits apparatus. The slits are in a plane (P), separated by a distance a ,and the pattern of interference is observed on a screen (E) found at a distance D from (P).

I- Interference in air

Consider many light filters, each allowing the transmission of a specific monochromatic radiation. For each radiation of wavelength λ in air , we measure the distance x = 5i along which five interfringe distances extend. The results obtained are tabulated as in the table below.

λ(in nm)	470	496	520	580	610
x = 5i (in mm)	11.75	12.40	13.00	14.50	15.25
i (in mm)					

1) a) Complete the table.

b) i- Show that the expression of i as a function of λ is of the form $i = \alpha\lambda$ where α is a positive constant.

ii- Calculate α.

iii- Deduce the value of the ratio $\frac{D}{a}$.

2) We move (E) by 50 cm away from (P). We find that, for the radiation of wavelength λ = 496 nm in air, five interfringe distances extend over a distance of 18.6 mm. Determine the value of D.

3) Deduce the value of a.

II- Interference in water

The radiation used now has a wavelength λ = 520 nm in air. The preceding apparatus is immersed completely in water whose index of refraction is n. The distance between the planes (E) and (P) is D and the distance between the slits is a.

1- The value of the wavelength λ of a luminous radiation changes when it passes from a transparent medium into another. Why?

2-The interference fringes in water seem closer than in air. Why ?

3- In water , five interfringe distances extend over a distance of 9.75 mm. Determine the value of n.

Fourth exercise (7pts) The Technetium 99

A – A bit of history…

In 1937, Pierrier and Sègre obtained, for the first time, an isotope of technetium $^{99}_{43}Tc$ by bombarding the nuclei of molybdenum $^{98}_{42}Mo$ with an isotope of hydrogen $^{A}_{Z}H$ according to the following reaction:

$$^{98}_{42}Mo + ^{A}_{Z}H \longrightarrow ^{99}_{43}Tc + ^{1}_{0}n$$

Determine Z and A specifying the laws used .

B- Production of technetium 99 at the present time and its characteristic

The isotope $^{99}_{43}Tc$ is actually obtained in a generator molybdenum/technetium, starting from the isotope $^{99}_{42}Mo$ of molybdenum. This molybdenum is a β^- emitter.

1) Write the equation corresponding to the decay of $^{99}_{42}Mo$.

2) Determine, in MeV, the energy liberated by this decay.

3) Most of the technetium nuclei obtained are in an exited state [$^{99}_{43}Tc^*$]

a- i) Complete the equation of the following downward transition $^{99}_{43}Tc^* \longrightarrow ^{99}_{43}Tc + \ldots\ldots$

ii) Specify the nature of the emitted radiation.

b- The energy liberated by this transition, of value 0.14 MeV, is totally carried by the emitted radiation; the nuclei [$^{99}_{43}Tc^*$] and $^{99}_{43}Tc$ are supposed to be at rest.

i) Determine, in u, the mass of the $^{99}_{43}Tc^*$ nucleus.

ii) Calculate the wavelength of the emitted radiation.

C- Using technetium 99 in medicine

The isotope $^{99}_{43}Tc$ is actually often used in medical imaging. The generator molybdenum/technetium is known, in medicine, by the name "technetium cow ". Also , the daily preparation of the medically needed technetium 99, of half-life $T_1 = 6$ hours, starting from its " parent " the molybdenum of half-life $T_2 = 67$ hours, allows a weekly supply.

1) Why is it preferable , in medical service that requires the use of technetium 99, to keep a reserve of molybdenum 99 and not a reserve of technetium 99 ?

2) Determine the number of technetium 99 nuclei obtained from a mass of 1g of molybdenum 99 at the end of 24 hours. Deduce the mass of these technetium nuclei.

Given: Masses of nuclei and particles: $^{99}_{42}Mo = 98.88437$ u; $^{99}_{43}Tc = 98.88235$ u; $^{0}_{-1}e = 55\times10^{-5}u$.

1u = 931.5 MeV/c^2 = 1.66 $\times10^{-27}$ kg ;

Planck's constant: h = 6.63 $\times10^{-34}$ J.s ;

1eV = 1.6 $\times10^{-19}$ J

c = 3 $\times10^{8}$ m/s .

أسس التصحيح لشهادة العلوم العامة لمادة الفيزياء . دورة ٢٠٠٥ الاستثنائية

First exercise. (7pts)

1)

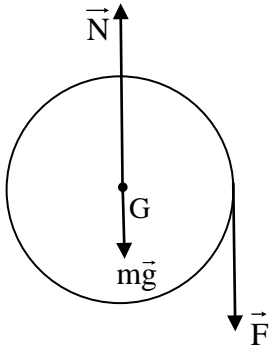

a – The weight $m\vec{g}$, the reaction $\vec{N}$ and the force $\vec{F}$ (½)

b- $\mathcal{M}(m\vec{g}) = \mathcal{M}(\vec{N}) = 0$ (on the axis)

$\mathcal{M}(\vec{F}) = M \Rightarrow \sum \mathcal{M} = M$ (½)

c- $\frac{d\sigma}{dt} = I_0\ddot{\theta} = M \square \ddot{\theta} = \frac{M}{I_0}$ = cte and $\dot{\theta}_0 = 0 \Rightarrow$ Motion is uniformly accelerated. (¾)

2) a- $\frac{d\sigma}{dt} = M \Rightarrow \sigma = Mt + \sigma_0 \quad \sigma_0 = I_0\theta_0' = 0 \Rightarrow \sigma = Mt$ (¾)

b- $I_0\theta' = Mt \Rightarrow I_0 = \frac{Mt}{\theta'} = \frac{0{,}2\times 5}{2\times\pi\times 80} = 2\times 10^{-3}\,Kgm^2$ (½)

B- 1) M.E= $\frac{1}{2}I\theta'^2 - mgR\cos\theta$ (1)

2) $\frac{dME}{dt} = 0 \Rightarrow I\,\theta'\theta'' + mg\,R\theta'\sin\theta = 0$ or $\sin\theta = \theta \Rightarrow \theta'' + mg\frac{R}{I}\theta = 0$ (1)

3) $\omega^2 = \frac{mgR}{I} \Rightarrow T = 2\pi\sqrt{\frac{I}{mgR}}$ (½)

4) $T = \frac{7.7}{10} = 0.77$ s thus :

$I = \frac{T^2 mgR}{4\pi^2} = \frac{(0.77)^2\times 0.4\times 10\times 0.1\times(0.32)^2}{4} = 6.07\times 10^{3}\,kgm^2$ (1)

5) The relation $I = I_0 + mR^2$ gives $I_0 = 6\times 10^{-3} - 0.4\,(0.1)^2 = 2\times 10^{-3}$ kgm² (½)

Secon exercies (7 pts)

1)

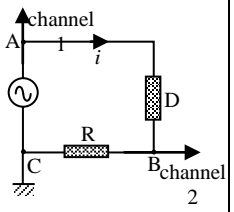

connections (½)

2) a- $\omega = 100\pi = \frac{2\pi}{T} \Rightarrow T = 2\times 10^{-2}\,s = 20ms$ (½)

b- T corresponds to 4 div ; thus 4 div $\Rightarrow 2\times 1\,0^{-2}\,s \Rightarrow$ 1 div. Corresponds to 5 ms => S_h = 5 ms/div (¾)

3) a- $i = \frac{u_{BC}}{R}$. Then i is the image of u_{BC} (½)

b- (D) is a capacitor since the current i leads the voltage u_{AC} (½)

4) a- $|\varphi| = \frac{2\pi\times 0.5}{4} = \frac{\pi}{4}$ rad ; u_{BC} leads u_{AC} by $\frac{\pi}{4}$ rad (¾)

b- U_{mR} = 2 div × 2 V/div = 4 V $\Rightarrow I_m = \frac{U_{mR}}{R} = \frac{4}{40} = 0.1A$ (¾)

c- $i = 0{,}1\cos(100\pi t + \frac{\pi}{4})$ (½)

5) $i = C\frac{du_{AB}}{dt} \Rightarrow u_{AB} = \frac{1}{C}\int i\,dt = \frac{0{,}1}{100\pi C}\sin(100\pi t + \frac{\pi}{4})$ (1)

6) $u_{AC} = u_{AB} + u_{BC} \Rightarrow$

$4\sqrt{2}\cos(100\pi t) = \frac{0.1}{100\pi C}\sin(100\pi t + \frac{\pi}{4}) + 4\cos(100\pi t + \pi/4)$ (¼)

For t = 0 : $4\sqrt{2} = \frac{0.1}{100\pi C}\frac{\sqrt{2}}{2} + 4\frac{\sqrt{2}}{2} \Rightarrow C = 80\mu F$ (1)

Third exercies (6 ½ pts)

A- 1) The two sources are synchronous (¼)

2) The coherence (¼)

3) since the sources are synchronous and coherent (or coherent) (¼)

B-I – 1- a) Table (¾)

λ (innm)	470	496	520	580	610
5 i (in mm)	11.75	12.40	13.00	14.50	15.25
i (in mm)	2,35	2,48	2,60	2.90	3.05

b) i- $\frac{i}{\lambda} = \frac{2.35\times10^6}{470} = \frac{3.05\times10^6}{610}$ = ……..= 5000 = positive constant (½)

ii- $\frac{i}{\lambda}\alpha = 5000$ (¼)

iii- $i = \frac{\lambda D}{a} \Rightarrow \frac{i}{\lambda} = \alpha = 5000$ (¾)

2) The relation $i = \frac{\lambda D}{a}$ allows aus to write : $\frac{i_1}{i_2} = \frac{D_1}{D_2}$. Thus $\frac{2,48}{3.72} = \frac{D}{D+0.5}$ $\Rightarrow D = 1$ m (1)

3) $b = 5000 = \frac{D}{a} = \frac{1}{a}$ => a = 0.2 mm (½)

II- 1) $\lambda_{air} = \frac{c}{f}$; $\lambda_{water} = \frac{V}{f}$ => $\frac{\lambda_{water}}{\lambda_{air}} = \frac{V}{c} = \frac{1}{n} \Rightarrow \lambda_{water} < \lambda_{air}$ (½)

2) i is proprtional to λ ; upon passing from air to water, the wavelength decreases,this leads to a decre (½) the interfringe distance i and the system of fringes seems closer

3) $i_{water} = 1.95$ mm ; $\frac{i_{water}}{i_{air}} = \frac{\lambda_{water}}{\lambda_{air}} = \frac{1}{n}$; thus $\frac{1.95}{2.6} = \frac{1}{n}$,

We get: n = 1.33 (1)

Fourth exercise (7 pts)

A- Conservation of mass number: 98 + A = 99 + 1 ⇒ A = 2

Conservation of charge number: 42 + Z = 43 ⇒ Z = 1. (½)

B- 1) $^{98}_{42}Mo \longrightarrow {}^{99}_{43}Tc + {}^{0}_{1}e + {}^{0}_{0}\bar{\upsilon}$ (½)

2) $\Delta m = m_{before} - m_{after} = 98.88437 - 98.88235 - 55\times10^{-5} = 1.47\times10^{-3}$ u (½)

$E = \Delta m\, c^2 = 1,47\times10^{-3}\times 931.5 MeV/c^2 \times c^2 = 1.37$ MeV (¾)

3) a- i) $^{99}_{43}Tc^* \longrightarrow {}^{99}_{43}Tc + \gamma$ (½)

ii) Electromagnetic (¼)

b- i) The conservation of total energy gives :

$m(^{99}_{43}Tc^*)c^2 + E^*c = m(^{99}_{43}Tc)\,c^2 + Ec + E(\gamma) \Rightarrow m(^{99}_{43}Tc^*)c^2 = m(^{99}_{43}Tc)\,c^2 + E(\gamma)$ (1½)

$\Rightarrow m(^{99}_{43}Tc^*) = m(^{99}_{43}Tc) + \frac{E(\gamma)}{c^2} = 98.88235\text{ u} + \frac{0.14 MeV/c^2}{931.5}\text{ u} = 98.88250\text{ u}$

ii) $E_1 = \frac{hc}{\lambda} \Rightarrow \lambda = \frac{hc}{E_1} = \frac{6.63\times10^{-34}\times3\times10^8}{0.14\times1.60\times10^{13}} = 8.88\times10^{-12}$ m (½)

C- 1) The molybdenum 99 has a half-life 10 times longer than that of technetium99, it thus lasts stored for a longer time (½)

2) The number of nuclei of $^{99}_{42}Mo$ at the instant $t_0 = 0$ is :

$N_o = \frac{10^{24}}{1.66\times98.88437} = 6.09\times10^{21}$ nuclei (1/2) the number of $^{99}_{42}Mo$ nuclei at the instant t = 24 h is

$N = N_o e^{-\lambda t} = 6.09\times10^{21} e^{-\frac{0.693\times24}{67}} = 4.75\times10^{21}$ nuclei (1/2)

The number of technetium nuclei obtained at the end of 24 hours is : $N_0 - N = 1.34\times10^{21}$ nuclei

The mass of Tc is : $1.34\times10^{21}\times98.88235\times1.66\ 10^{-27} = 0.22$ g (1/2)