وزارة التربية والتعليم العالي
المديرية العامة للتربية
دائرة الامتحانات

امتحانات الشهادة المتوسطة

دورة سنة ٢٠٠٧ الإكمالية الاستثنائية

مسابقة في مادة علوم الحياة والأرض
المدة: ساعة واحدة

الاسم:
الرقم:

Answer the following questions.

Question I (3 points)

Indicate the correct expressions and correct the false one(s).

1- The contraction of the esophagus permits the progression of food towards the stomach.
2- Bile facilitates the digestion of proteins by emulsifying it.
3- The sigmoid valves prevent the back flow of blood into the ventricles.
4- During diastole, the myocardium contracts.

Question II

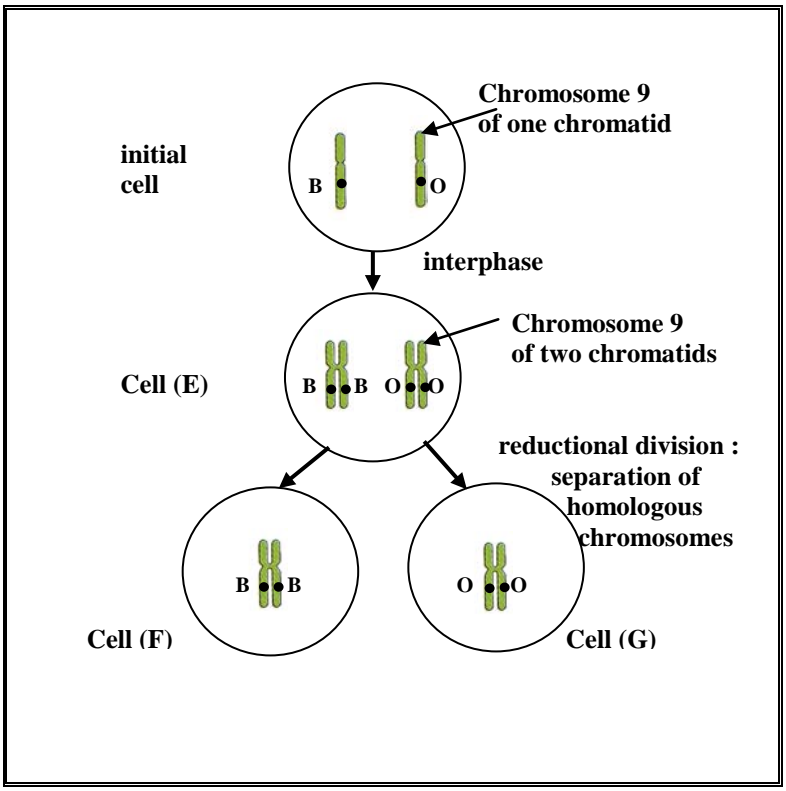

(5 points)

The adjacent document represents some phases of a cellular division. For simplicity, we represent only the chromosome pair **9** where alleles (**B** and **O**) of the gene determining blood group in humans are localized.

1-By referring to the given document :

- **a-** Describe the modification that occurs on chromosome number **9** as the **initial cell** transforms to **cell (E).**
- **b-** Compare the number of chromosomes in cells **(E)**, **(F)** and **(G)**.
- **c-** Pick out the cause of the difference in the number of chromosomes in these cells (**E, F** and **G**).

2- a- Precise the number of cells produced by cells **(F)** and **(G)** after the second meiotic division.

b- Do the cells obtained at the end of meiosis carry the same genetic information? Justify the answer by reffering to the document and to the acquired knowledge .

Question III (6 points)

Cystic fibrosis is a severe genetic disease characterized by digestive and respiratory troubles. It is due to a gene localized on chromosome **7**. This gene exists in multiple alleles. If each chromosome of the pair **7** carries the allele **m** responsible for the disease, the individual will be affected. If one of the two chromosomes **7** carries the normal allele **N** and the other chromosome carries allele **m**, the individual won't be affected.

1- Pick out from the text :
- **a-** the characteristics of cystic fibrosis.
- **b-** the cause of such a disease.

2- Is the allele responsible for cystic fibrosis dominant or recessive? Justify the answer .

3- A normal homozygous woman married a normal heterozygous man.
- **a-** Write the genotype of this woman and that of her husband.
- **b-** Do the necessary factorial analysis to determine whether this couple is in risk of having a sick child.

Question IV (6 points)

In a region polluted by sulfur dioxide gas (SO_2), we noticed that the number of hospitalized patients for respiratory difficulties varies with the content of SO_2 in air (**document 1**).

1- Represent, in the form of a table, the variation of the number of hospitalized patients in function of the quantity of sulfur dioxide gas in air.

2- Analyze the graph of **document 1**. What do you conclude?

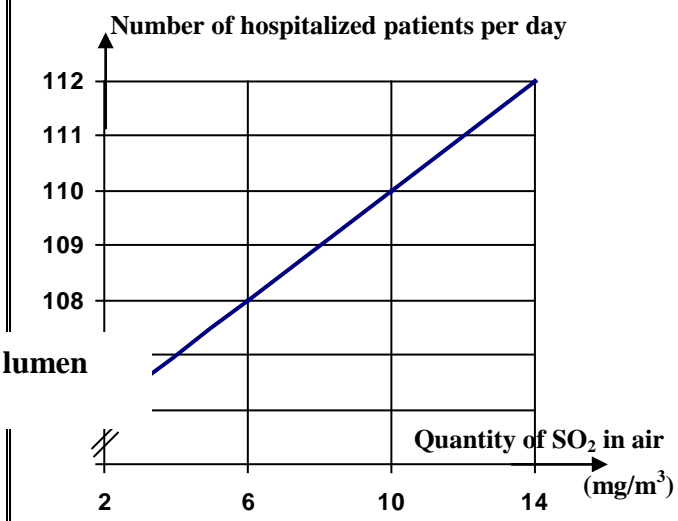

Document 1

Document 2 shows the aspect of the bronchi of a healthy individual **A** and of another individual **B** who lives in this region polluted by SO_2.

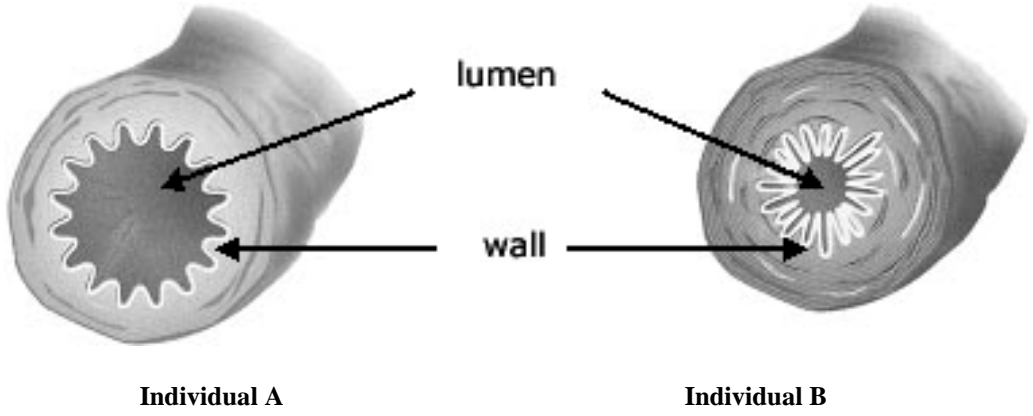

Document 2

3- Compare the aspect of the bronchi of these two individuals (**document 2**).
Derive the effect of sulfur dioxide on the bronchi and its consequence on respiration.

اسس التصحيح
مسابقة في علوم الحياة والارض

Question I (3 points)

1- True. **(0.5 pt)**

2- False.
Bile facilitates the digestion of lipids by emulsifying it. **(1 pt)**

3- True. **(0.5 pt)**

4- False.
During diastole, the myocardium relaxes.
or
During systole the myocardium contracts. **(1 pt)**

Question II (5 points)

1- a- The initial cell contains a pair of chromosome **9**, each is single chromatid. One chromosome carries allele **B** and the other chromosome carries allele **O**. After interphase, this cell becomes cell **(E)** containing 2 chromosomes No. 9 , each of two chromatids carrying the same type of allele.
(1.5 pt)

b- Cell **(E)** contains 2 chromosomes **9**, where as each of the two cells **(F)** and **(G)** contains one chromosome **9** which is half the number of chromosomes in cell **E**. **(1 pt)**

c- The cause of such a difference is reductional division or separation of homologous chromosomes.
(0.5 pt)

2- a- Four cells. **(0.5 pt)**

b- No, **(0.5 pt)**
because the 2 cells produced by cell **(F)** carry allele **B**, where as the 2 cells produced by cell **(G)** carry allele **O**. Allele **B** carries genetic information which is different from the genetic information carried by allele **O**. **(1 pt)**

Question III (6 points)

1- a- The characteristics of cystic fibrosis are digestive and respiratory troubles. **(1 pt)**

b- The cause of this disease is a gene localized on chromosome **7**
Or
is due to the presence of allele m on each of the chromosome pair 7. **(1 pt)**

2- It is recessive, **(0.5 pt)**
because for an individual to be affected it is necessary that each of the chromosomes pair **7** carries the allele **m**.
Or
Non affected individuals can have one chromosome 7 carrying the normal allele N and the other chromosome carrying allele **m** responsible for the disease, in this case, the dominant normal allele **N** masks the recessive allele **m.** **(1 pt)**

3- a- Genotype of the woman : **NN** **(0.25 pt)**
Genotype of the husband : **Nm**. **(0.25 pt)**

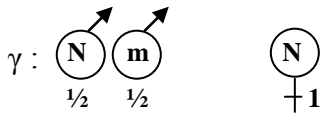

b-
Genotypes of parents : ♂ **Nm** × ♀ **NN** **(0.25 pt)**

(0.75 pt)

Table of cross :

♀ \ ♂	N ½	m ½
N 1	NN ½	Nm ½

(0.5 pt)

According to the table, all children would be healthy. Thus, this couple is not in risk of having an affected child. **(0.5 pt)**

<u>Question IV</u> (6 points)

1-

Quantity of SO_2 in air (mg/m^3)	2	6	10	14
Number of hospitalized patients per day	106	108	110	112

Title : Table showing the variation of the number of hospitalized patients in function of the quantity of SO_2 in air. **(1.5 pt)**

2- The number of hospitalized patients is 106 patients/day when the quantity of SO_2 in air is $2mg/m^3$. This number increases progressively with the increase in the quantity of SO_2 and reaches 112 patients/day when the quantity of SO_2 reaches $14mg/m^3$. **(1.5 pt)**
This indicates that the number of hospitalized patients is proportional to the quantity of SO_2 in air. Therefore, sulfur dioxide is a polluting substance in air that favors respiratory difficulties. **(1 pt)**

3- The lumen of the bronchus of individual **B** is smaller than the lumen of the bronchus of the healthy individual **A**. While, the wall of the bronchus of individual **B** is thicker than the wall of the bronchus of individual **A**. **(1 pt)**
This shows that sulfur dioxide narrows the bronchi which in turn, renders the circulation of air in the bronchi difficult leading to respiratory problems. **(1 pt)**